Mystery in Alaska: Why Have All the Sea Lions Gone?

by
Frank J. Dinan, Thomas R. Stabler, and **Renee A. Larson**
Department of Chemistry and Biochemistry
Canisius College, Buffalo, NY

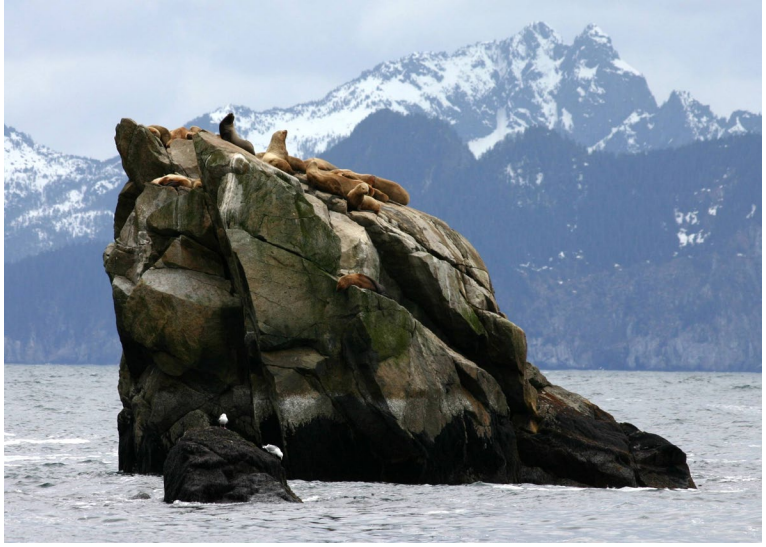

Part I – West vs. East

Studies conducted by the Alaska Fisheries Science Center of the National Marine Mammal Laboratory have established that Steller sea lions have been disappearing at an alarming rate in Alaskan waters. Since the 1970s, these marine mammals have experienced a severe overall decrease in population, but the decrease has not been uniform. The region from the Prince William Sound through the Aleutian Islands has observed an 85–90% decrease in the abundance of these creatures; this region contains the Western stock of Steller sea lions, as illustrated in Figure 1. The Eastern stock, also seen in Figure 1, is located on the southeast coast of Alaska and its Steller sea lion population is increasing modestly (Figure 2).

Figure 1. Distribution

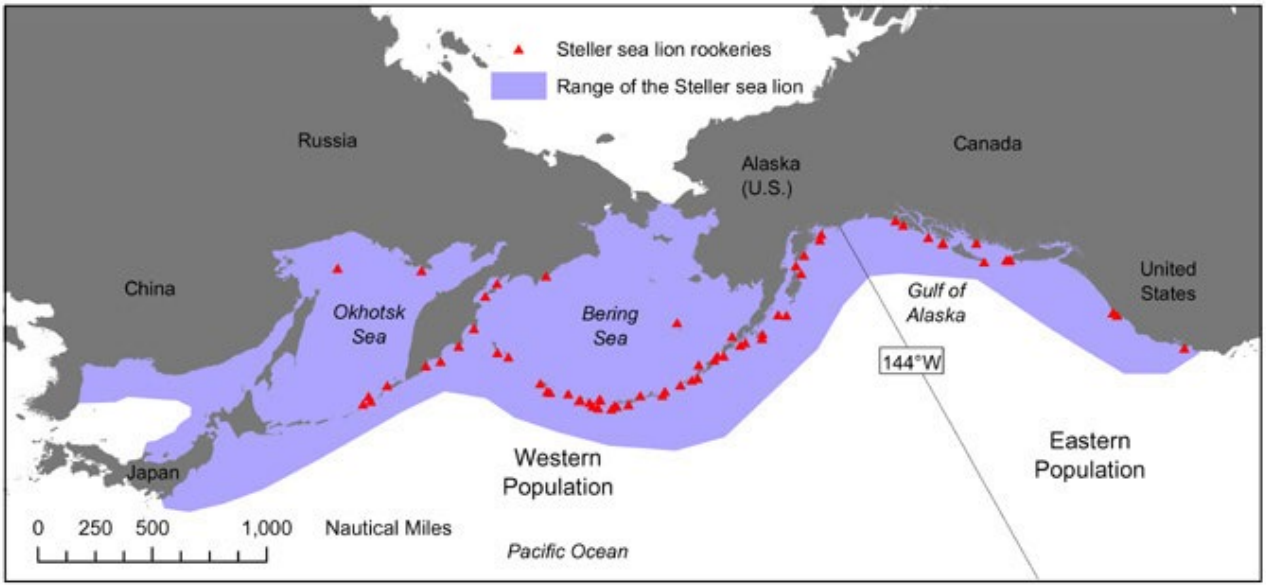

Credits: Figure 1 courtesy of the Alaska Fisheries Science Center, National Oceanic and Atmospheric Administration (NOAA). Photo of Stellar sea lions in Resurrection Bay by Frank Kovalchek, Creative Commons Attribution 2.0 License.

Figure 2. Steller Sea Lion Populations

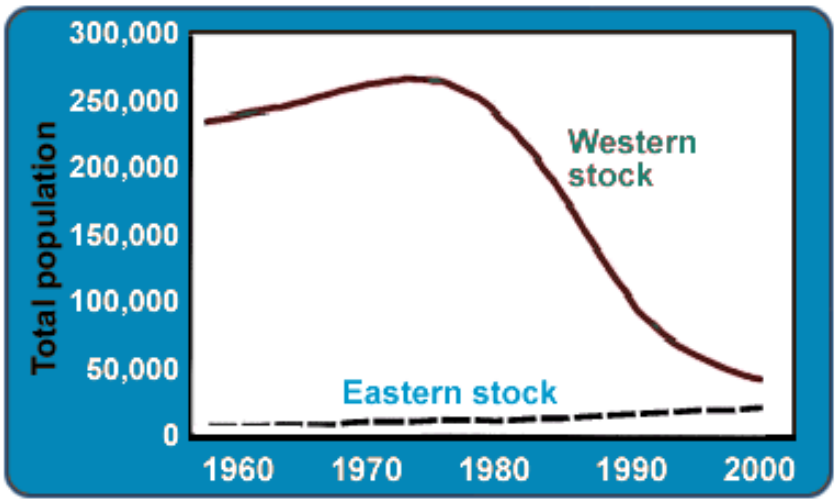

Estimated numbers of Steller sea lions (all ages) in Alaska from 1956 to 2000 (from Trites & Larkin, 1996; A.W. Trites, unpublished data). Figure used with permission of the North Pacific Universities Marine Mammal Research Consortium.

There is particular concern regarding the Western stock of sea lion pups. Most of these juveniles don't survive more than three years and therefore many do not reach sexual maturity, which occurs in males between 3 to 8 years of age and in females at an average age of 4.6 years (Pilcher, 1981). Because of their small size, the sea lion pups are more vulnerable to changes in their environment and are less able to adapt to these changes. While they have higher energy needs for growth and development, the pups are inexperienced hunters, inefficient at catching prey, and largely dependent on their mothers for survival.

Questions

1. List several possible reasons for the decline of the Steller sea lion population.

2. Can any of your reasons explain why the Western sea lion stock is decreasing and the Eastern stock is modestly increasing? If so, how?

References

Pilcher, K.W., and D.G. Calkins. 1981. Reproductive biology of Steller sea lions in the Gulf of Alaska. *Journal of Mammalogy* 62(3): 599–605.

Trites, A.W., and P.A. Larkin. 1996. Changes in the abundance of Steller sea lions *(Eumetopias jubatus)* in Alaska from 1956 to 1992: How many were there? *Aquatic Mammals* 22.3, 153–166. **https://doi.org/10.1046/j.1365-2907.2003.00009.x**

Part II –Pollock vs. Herring

Steller sea lions are powerful predators, feeding on almost any smaller fish found in their habitat. However, two fish comprise a majority of the sea lions' diet: pollock and herring. Herring are small schooling fish that can be fed upon in large numbers. Contrastingly, pollock are larger, more solitary, and difficult for the sea lions to catch and digest.

In 1970, the Federal government, prompted by environmental groups that argued that the pollock population was declining in western Alaskan waters, introduced a ban on the commercial fishing of pollock from the southwestern coast of Alaska through the Aleutian Islands. This ban altered the western waters' ecosystem, but left that of the waters along the southeast Alaskan coast largely unchanged. While fish populations in the southeast remained unchanged, relative fish populations in the southwest flip-flopped, with herring becoming less plentiful and pollock more abundant. (A portion of the fish community was salmon, and this remained unchanged with the change in fishing regulations in both the southwest and southeast.)

As the ecosystem in southwest Alaskan waters changed, the population of the Western stock of Steller sea lions also changed. A census of the populations of pollock, herring, and the Western stock of Steller sea lions in southwest Alaska disclosed striking trends, which are illustrated in Figure 3. It was also observed that the Western stock exhibited a far higher pup fatality rate than that observed in the Eastern stock (Rosen, 2000).

Steller sea lions give birth to a single pup. The age of weaning for pups is variable, ranging from one to three years. While the pups suckle, they do not hunt and are dependent on their mothers for food (Alaska, 2007).

The data in Figure 3 show the trends in the relative numbers of pollock, herring, and sea lions (Thorne, 2009).

Figure 3. Population Trends

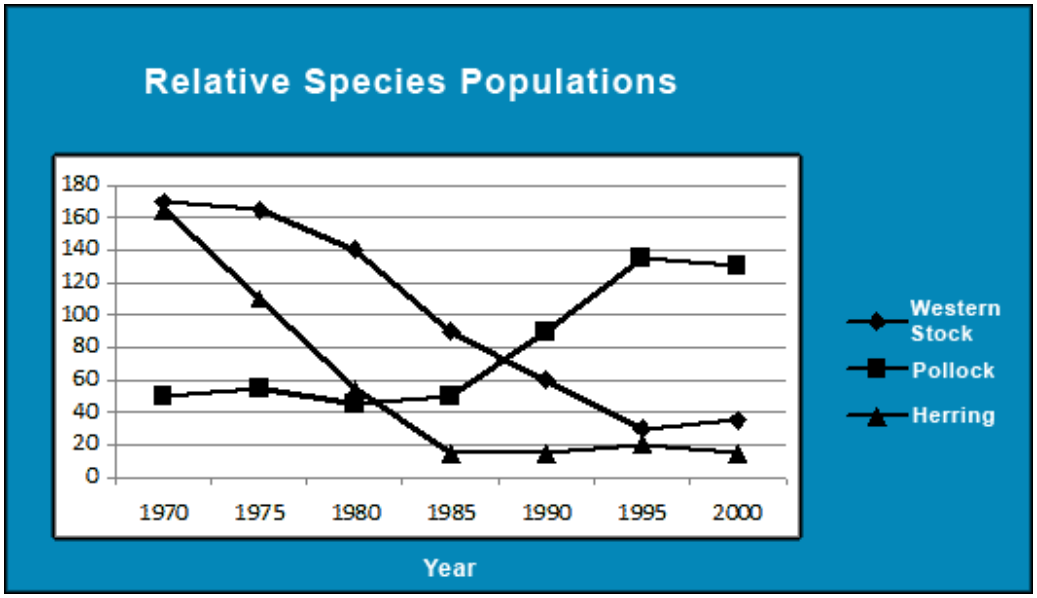

Graph based on based on Thorne, 2009.

Questions

1. How would the shift in fish populations (i.e., a decline in herring and increase in pollock in the southwest) affect the diets of the Western and Eastern stocks of Steller sea lions?
2. Formulate a hypothesis that explains why the population of the Western sea lion stock is declining while that of the Eastern stock is increasing.
3. Would the hypothesis that you have developed account for the higher pup mortality rate observed in the Western sea lion stock? How?
4. Formulate and describe an experiment that could be used to test your hypothesis.

References

Alaska Department of Fish and Game. Steller Sea Lion: Wildlife Notebook Series. 2007. **http://www.adfg.state.ak.us/pubs/notebook/marine/sealion.php** Last accessed 6/10/09.

Rosen, D.A.S., and A.W. Trites. 2000. Pollock and the decline of Steller sea lions. *Canadian Journal of Zoology* 78(7): 1243–1250.

Thorne, R.E. 2009. The Role of Pacific Herring as Critical Winter Forage for Steller Sea Lions Final Report. http://www.pwssc.org/research/biological/Stellar/StellerSeaLionFinalReport.pdf Last accessed: 6/8/09.

Part III – Diet vs. Energy Requirements

An experiment was conducted at the Vancouver Aquarium Marine Science Centre to compare the relative effects of eating pollock and herring on Steller sea lions (Alaska Fisheries Science Center, 1994). Releasing live, swimming prey for sea lions to chase and capture in two very large tanks simulated the natural habitat of the Steller sea lions. The first group of sea lions was placed in a tank where they preyed upon herring as their only food source. A second sea lion group preyed exclusively on pollock in an otherwise comparable second tank. The sea lions were allowed to eat as much of each of these types of fish as they desired. Those fed herring all gained weight during the course of the experiment while those consuming exclusively pollock all lost weight.

This experiment was then extended for the second group. This group's diet was switched so that they ate strictly herring rather than pollock. Under these conditions, the sea lions reversed their weight loss and experienced a steady weight gain. It was also noted that sea lion pups exhibited the most dramatic weight losses and gains during each of these experiments.

The researchers compared the amount of energy available to the Steller sea lions when eating pollock to that available when they fed on herring. Pollock is a lean, low fat fish; it contains 1% fat and 20% protein and 79% carbohydrate. Herring is a fatty fish; it contains 10% fat, 19% protein, and 71% carbohydrate (Donnelly, 2003). It was also found that the larger pollock is a more difficult fish for the sea lions to digest than the smaller herring.

This experiment highlighted the importance of meeting energy requirements for marine mammals to live healthy lives. There are three general types of foods from which sea lions obtain energy: fats, carbohydrates, and proteins. Fats contain 9 calories per gram while proteins and carbohydrates afford only 4 calories per gram. To thrive, any species must consume food that provides enough net energy to sustain a healthy body.

Calculations

1. Calculate the number of calories a sea lion would consume when eating 100 grams each of pollock and herring. Base your calculations on the fat, carbohydrate, and protein content of each of these fish.
   a. Total calories per 100g of pollock = fat contribution + protein contribution + carbohydrate contribution
   b. Total calories per 100g of herring = fat contribution + protein contribution + carbohydrate contribution
2. Calculate the percent of calories obtained from fat, carbohydrate, and protein in both herring and pollock.

Questions

1. Based on your calculations, which fish—pollock or herring—better meets the energy needs of the Steller sea lions?
2. Since the sea lions in each tank were allowed to eat unlimited amounts of prey, why did they lose weight when eating pollock? Why could they not just eat more pollock to maintain or increase their weight?
3. What is the significance of the fact that the sea lion pups were affected more than the adults? Why were the pups especially impacted? Explain your reasoning.

4. Using all of the information and the inferences you have drawn above, clearly explain why the Western stock of the Steller sea lion population is decreasing while that of the Eastern stock has remained steady in the 1970s and has increased modestly.

5. Propose a measure or measures that could be implemented to reverse the decline in the Western stock of Steller sea lions. Would you expect both support and opposition to the measure that you propose? If so, where would the opposition and support for your proposal come from?

References

Alaska Fisheries Science Center. National Marine Mammal Laboratory: Marine Mammal Species. 1994. **http://www.afsc.noaa.gov/nmml/species/species_steller.php** Last accessed: 5/20/08.

Donnelly, C.P., A.W. Trites, and D.D. Kits. 2003. Possible effects of pollock and herring on the growth and reproductive success of Steller sea lions. *British Journal of Nutrition* 33: 71–82.

Fritz, L.W., and S. Hinckley. 2005. A critical review of the regime shift—"junk-food"—nutritional stress hypothesis. *Marine Mammal Science* 21: 476–518.

Note

We have explored only one of the hypotheses that could account for the decline in the Western stock of Steller sea lions. Others exist that could also account for this decline. For example, a climate shift occurring in the region has also been proposed as a contributing cause (see Fritz and Hinkley, 2005). Time considerations prevent us from exploring these alternative proposals.

Copyright held by the **National Center for Case Study Teaching in Science**, University at Buffalo, State University of New York. Originally published September 22, 2009. Please see our **usage guidelines**, which outline our policy concerning permissible reproduction of this work.